New York State Testing Program

2022

Mathematics Test

munotes

Grade 8

Scoring Leader Materials

Training Set

munotes

Developed and published under contract with the New York State Education Department by Questar Assessment Inc., 5550 Upper 147th Street West, Minneapolis, MN 55124. Copyright © 2022 by the New York State Education Department. All rights reserved. This publication may be reproduced or transmitted for the purpose of scoring activities authorized by the New York State Education Department.

Grade 8 Mathematics Reference Sheet

CONVERSIONS

1 inch = 2.54 centimeters
1 meter = 39.37 inches
1 mile = 5,280 feet
1 mile = 1,760 yards
1 mile = 1.609 kilometers

1 kilometer = 0.62 mile
1 pound = 16 ounces
1 pound = 0.454 kilogram
1 kilogram = 2.2 pounds
1 ton = 2,000 pounds

1 cup = 8 fluid ounces
1 pint = 2 cups
1 quart = 2 pints
1 gallon = 4 quarts
1 gallon = 3.785 liters
1 liter = 0.264 gallon
1 liter = 1,000 cubic centimeters

FORMULAS

Triangle	$A = \frac{1}{2}bh$
Parallelogram	$A = bh$
Circle	$A = \pi r^2$
Circle	$C = \pi d$ or $C = 2\pi r$
General Prisms	$V = Bh$
Cylinder	$V = \pi r^2 h$
Sphere	$V = \frac{4}{3}\pi r^3$
Cone	$V = \frac{1}{3}\pi r^2 h$
Pythagorean Theorem	$a^2 + b^2 = c^2$

munotes

2-Point Holistic Rubric

2 Points	A 2-point response includes the correct solution to the question and demonstrates a thorough understanding of the mathematical concepts and/or procedures in the task. This response • indicates that the student has completed the task correctly, using mathematically sound procedures • contains sufficient work to demonstrate a thorough understanding of the mathematical concepts and/or procedures • may contain inconsequential errors that do not detract from the correct solution and the demonstration of a thorough understanding
1 Point	A 1-point response demonstrates only a partial understanding of the mathematical concepts and/or procedures in the task. This response • correctly addresses only some elements of the task • may contain an incorrect solution but applies a mathematically appropriate process • may contain the correct solution but required work is incomplete
0 Points*	A 0-point response is incorrect, irrelevant, incoherent, or contains a correct solution obtained using an obviously incorrect procedure. Although some elements may contain correct mathematical procedures, holistically they are not sufficient to demonstrate even a limited understanding of the mathematical concepts embodied in the task.

* Condition Code A is applied whenever a student who is present for a test session leaves an entire constructed-response question in that session completely blank (no response attempted).

munotes

3-Point Holistic Rubric

3 Points	A 3-point response includes the correct solution(s) to the question and demonstrates a thorough understanding of the mathematical concepts and/or procedures in the task. This response • indicates that the student has completed the task correctly, using mathematically sound procedures • contains sufficient work to demonstrate a thorough understanding of the mathematical concepts and/or procedures • may contain inconsequential errors that do not detract from the correct solution(s) and the demonstration of a thorough understanding
2 Points	A 2-point response demonstrates a partial understanding of the mathematical concepts and/or procedures in the task. This response • appropriately addresses most but not all aspects of the task using mathematically sound procedures • may contain an incorrect solution but provides sound procedures, reasoning, and/or explanations • may reflect some minor misunderstanding of the underlying mathematical concepts and/or procedures
1 Point	A 1-point response demonstrates only a limited understanding of the mathematical concepts and/or procedures in the task. This response • may address some elements of the task correctly but reaches an inadequate solution and/or provides reasoning that is faulty or incomplete • exhibits multiple flaws related to misunderstanding of important aspects of the task, misuse of mathematical procedures, or faulty mathematical reasoning • reflects a lack of essential understanding of the underlying mathematical concepts • may contain the correct solution(s) but required work is limited
0 Points*	A 0-point response is incorrect, irrelevant, incoherent, or contains a correct solution obtained using an obviously incorrect procedure. Although some elements may contain correct mathematical procedures, holistically they are not sufficient to demonstrate even a limited understanding of the mathematical concepts embodied in the task.

* Condition Code A is applied whenever a student who is present for a test session leaves an entire constructed-response question in that session completely blank (no response attempted).

munotes

2022 2- and 3-Point Mathematics Scoring Policies

Below are the policies to be followed while scoring the mathematics tests for all grades:

1. If a student shows the work in other than a designated "Show your work" or "Explain" area, that work should still be scored.
2. If the question requires students to show their work, and the student shows appropriate work and clearly identifies a correct answer but fails to write that answer in the answer space, the student should still receive full credit.
3. If students are directed to show work or provide an explanation, a correct answer with **no** work shown or **no** explanation provided, receives **no** credit.
4. If students are **not** directed to show work, any work shown will **not** be scored. This applies to items that do **not** ask for any work and items that ask for work for one part and do **not** ask for work in another part.
5. If the student provides one legible response (and one response only), the rater should score the response, even if it has been crossed out.
6. If the student has written more than one response but has crossed some out, the rater should score only the response that has **not** been crossed out.
7. If the student provides more than one response, but does not indicate which response is to be considered the correct response and none have been crossed out, the student shall not receive full credit.
8. If the student makes a conceptual error (that is an error in understanding rather than an arithmetic or computational error), that student shall not receive more than 50% credit.
9. Trial-and-error responses are **not** subject to Scoring Policy #6 above, since crossing out is part of the trial-and-error process.
10. If a response shows repeated occurrences of the same conceptual error within a question, the conceptual error should **not** be considered more than once in gauging the demonstrated level of understanding.
11. In questions requiring number sentences, the number sentences must be written horizontally.
12. When measuring angles with a protractor, there is a +/- 5 degrees deviation allowed of the true measure.
13. Condition Code A is applied whenever a student who is present for a test session leaves an entire constructed-response question in that session completely blank (no response attempted). This is not to be confused with a score of zero wherein the student does respond to part or all of the question but that work results in a score of zero.

mundots

41

A camper lights an oil lantern at 12 noon and lets it burn continuously. Once the lantern is lit, the lantern burns oil at a constant rate each hour. At 2 p.m., the amount of oil left in the lantern is 63 ounces. At 5 p.m., the amount of oil left in the lantern is $61\frac{1}{2}$ ounces. Based on the average rate of oil burning per hour, how much oil, in ounces, was in the lantern at 12 noon?

Show your work.

munotes

Answer _____ ounces

EXEMPLARY RESPONSE

41

A camper lights an oil lantern at 12 noon and lets it burn continuously. Once the lantern is lit, the lantern burns oil at a constant rate each hour. At 2 p.m., the amount of oil left in the lantern is 63 ounces. At 5 p.m., the amount of oil left in the lantern is $61\frac{1}{2}$ ounces. Based on the average rate of oil burning per hour, how much oil, in ounces, was in the lantern at 12 noon?

Show your work.

$$\text{Rate of change} = \frac{\Delta\text{ounces}}{\Delta\text{hours}} = \frac{63 - 61\frac{1}{2}}{5\text{ p.m.} - 2\text{ p.m.}} = \frac{1\frac{1}{2}}{3} = \frac{1\text{ ounce}}{2\text{ hours}}$$

Since noon to 2 p.m. = 2 hours

$2 \times \frac{1}{2} = 1$ ounce

So, the amount of oil in the lantern at 12 noon is:

$63 + 1 = 64$ ounces

or other valid process

munotes

Answer 64 ounces

41

A camper lights an oil lantern at 12 noon and lets it burn continuously. Once the lantern is lit, the lantern burns oil at a constant rate each hour. At 2 p.m., the amount of oil left in the lantern is 63 ounces. At 5 p.m., the amount of oil left in the lantern is $61\frac{1}{2}$ ounces. Based on the average rate of oil burning per hour, how much oil, in ounces, was in the lantern at 12 noon?

Show your work.

It burns at a constant rate each hour.
2 p.m: 63 ounces
5 p.m $61\frac{1}{2}$
3 hours difference
$63 - 61.5 = 1.5$
$1.5 \div 3 = .5$
1 p.m: 63.5 12 p.m: 64 ounces

Answer 64 ounces

munotes

Score Point 2 (out of 2 points)

This response demonstrates a thorough understanding of the mathematical concepts and procedures in the task. The rate of change is correctly calculated and applied to determine the correct amount of oil in the lantern at 12 noon. This response is complete and correct.

GUIDE PAPER 2

41

A camper lights an oil lantern at 12 noon and lets it burn continously. Once the lantern is lit, the lantern burns oil at a constant rate each hour. At 2 p.m., the amount of oil left in the lantern is 63 ounces. At 5 p.m., the amount of oil left in the lantern is $61\frac{1}{2}$ ounces. Based on the average rate of oil burning per hour, how much oil, in ounces, was in the lantern at 12 noon?

Show your work.

2pm: 63 ounces of oil
5pm: $61\frac{1}{2}$ (61.5) ounces of oil

constant rate: -.5
or
$-\frac{1}{2}$

2pm: 63 -.5
3pm: $62\frac{1}{2}$ -.5
4pm: 62 -.5
5pm: $61\frac{1}{2}$

63 - 0.5 : 62.5
62.5 - .5 = 62
62 - .5 = 61.5

12pm: 64 +.5
1pm: $63\frac{1}{2}$ +.5
2pm: 63

Answer 64 ounces

munotes

Score Point 2 (out of 2 points)

This response demonstrates a thorough understanding of the mathematical concepts and procedures in the task. The rate of change is correctly calculated and applied to determine the correct amount of oil in the lantern at 12 noon. This response is complete and correct.

41

A camper lights an oil lantern at 12 noon and lets it burn continuously. Once the lantern is lit, the lantern burns oil at a constant rate each hour. At 2 p.m., the amount of oil left in the lantern is 63 ounces. At 5 p.m., the amount of oil left in the lantern is $61\frac{1}{2}$ ounces. Based on the average rate of oil burning per hour, how much oil, in ounces, was in the lantern at 12 noon?

Show your work.

$$\frac{63-61.5}{2-5} = \frac{1.5}{-3} = -.5$$

$Y=ax+b$

$63= -.5(2) + b$

$63= -1 + b$

$+1 \quad +1$

$64 = b$

Answer 64 ounces

munotes

Score Point 2 (out of 2 points)

This response demonstrates a thorough understanding of the mathematical concepts and procedures in the task. The rate of change is correctly calculated and the amount of oil in the lantern at 12 noon is correctly determined using an equation. This response is complete and correct.

GUIDE PAPER 4

41

A camper lights an oil lantern at 12 noon and lets it burn continuously. Once the lantern is lit, the lantern burns oil at a constant rate each hour. At 2 p.m., the amount of oil left in the lantern is 63 ounces. At 5 p.m., the amount of oil left in the lantern is $61\frac{1}{2}$ ounces. Based on the average rate of oil burning per hour, how much oil, in ounces, was in the lantern at 12 noon?

Show your work.

63-61 1/2=1 1/2
3 ÷ 1 1/2=.6
.6 × 2=1.2
63+1.2=64.2

munotes

Answer 64.2 ounces

Score Point 1 (out of 2 points)

This response demonstrates only a partial understanding of the mathematical concepts and procedures in the task. The rate of change is miscalculated due to a calculation error. The obtained rate of change is correctly used to determine the amount of oil in the lantern at 12 noon. This response correctly addresses only some elements of the task.

GUIDE PAPER 5

41

A camper lights an oil lantern at 12 noon and lets it burn continously. Once the lantern is lit, the lantern burns oil at a constant rate each hour. At 2 p.m., the amount of oil left in the lantern is 63 ounces. At 5 p.m., the amount of oil left in the lantern is $61\frac{1}{2}$ ounces. Based on the average rate of oil burning per hour, how much oil, in ounces, was in the lantern at 12 noon?

Show your work.

x_1 y_1
(2pm = 63)
x_2 y_2
(5pm = $61\frac{1}{2}$)

12

$\frac{y_2 - y_1}{x_2 - x_1}$

$\frac{61\frac{1}{2} - 63}{5 - 2}$

−0.5 per hour

$\frac{-1.5}{3} = -0.5$

$61\frac{1}{2}$
− 3.5
58

12
− 5

7 × −0.5 = −3.5

Answer 58 ounces

munotes

Score Point 1 (out of 2 points)

This response demonstrates only a partial understanding of the mathematical concepts and procedures in the task. The rate of change is correctly calculated, but the solution is determined for 12 midnight, not 12 noon. This response correctly addresses only some elements of the task.

GUIDE PAPER 6

41

A camper lights an oil lantern at 12 noon and lets it burn continously. Once the lantern is lit, the lantern burns oil at a constant rate each hour. At 2 p.m., the amount of oil left in the lantern is 63 ounces. At 5 p.m., the amount of oil left in the lantern is $61\frac{1}{2}$ ounces. Based on the average rate of oil burning per hour, how much oil, in ounces, was in the lantern at 12 noon?

Show your work.

$5-2=3$

$63-61\frac{1}{2}=1\frac{1}{2}$

$12 \to 2 = 2$ hrs

$1\frac{1}{2} \div 3 = \frac{3}{6}$

$\frac{3}{6} \times 2 = 1$

Answer 1 ounces

munotes

Score Point 1 (out of 2 points)

This response demonstrates only a partial understanding of the mathematical concepts and procedures in the task. The amount of oil burned in two hours is correctly calculated, but the final step of adding this amount to the 2 p.m. total is omitted. This response correctly addresses only some elements of the task.

GUIDE PAPER 7

41

A camper lights an oil lantern at 12 noon and lets it burn continously. Once the lantern is lit, the lantern burns oil at a constant rate each hour. At 2 p.m., the amount of oil left in the lantern is 63 ounces. At 5 p.m., the amount of oil left in the lantern is $61\frac{1}{2}$ ounces. Based on the average rate of oil burning per hour, how much oil in ounces was in the lantern at 12 noon?

you can find slope

subtract

add all together then divide by the number of items you have

Show your work.

12 noon → 2 hours → 2 p.m → 4 hours → 5 p.m

x → 63oz → 61.5oz

4 hours = 1.5 oz. decrease

$\frac{1.5\text{oz}}{4\text{ hours}}$ = 0.375 oz per hour

0.375 × 2 hours = 0.75 ounces

63 − 0.75 = 62.25 ounces

Answer 62.25 ounces

munotes

Score Point 0 (out of 2 points)

This response is not sufficient to demonstrate even a limited understanding of the mathematical concepts in the task. The difference between 2 p.m. and 5 p.m. is incorrectly calculated as four hours, which causes the rate of change to be incorrect. The amount of oil burned in two hours is subtracted from the amount of oil in the lantern at 2 p.m. when it should be added.

41

A camper lights an oil lantern at 12 noon and lets it burn continously. Once the lantern is lit, the lantern burns oil at a constant rate each hour. At 2 p.m., the amount of oil left in the lantern is 63 ounces. At 5 p.m., the amount of oil left in the lantern is $61\frac{1}{2}$ ounces. Based on the average rate of oil burning per hour, how much oil, in ounces, was in the lantern at 12 noon?

Show your work.

$63 - 61\frac{1}{2} = 1\frac{1}{2}$

$63 + 1\frac{1}{2} = 64\frac{1}{2}$

Answer $64\frac{1}{2}$ ounces

munotes

Score Point 0 (out of 2 points)

This response is not sufficient to demonstrate even a limited understanding of the mathematical concepts in the task. An incorrect procedure is used to obtain an incorrect solution.

42

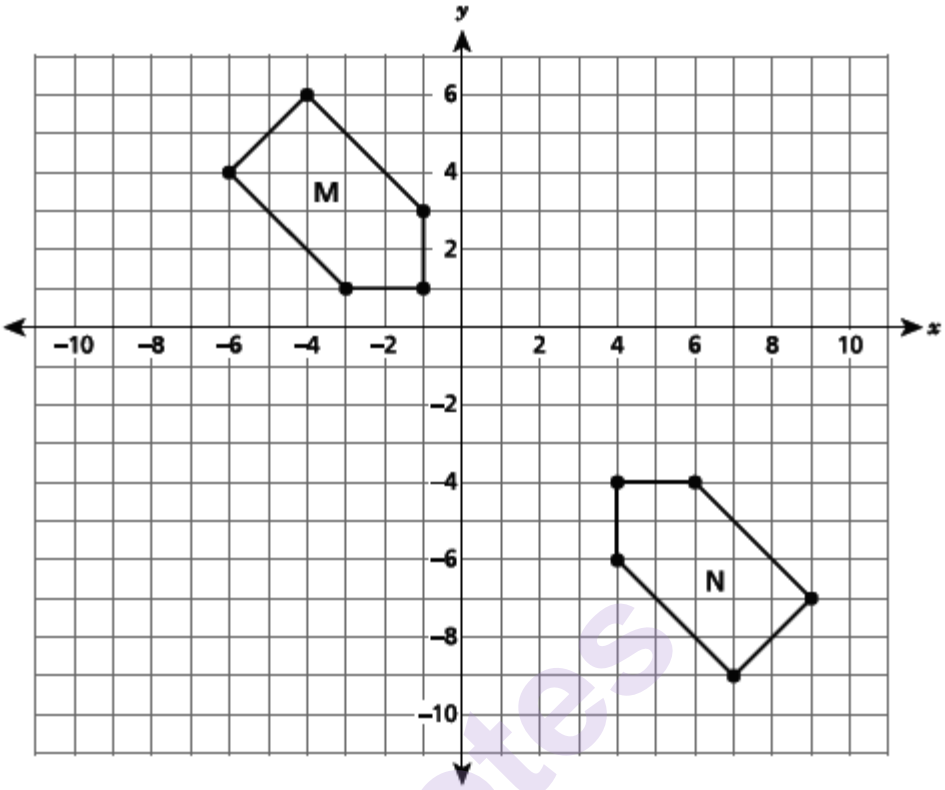

Figure M and its congruent image, figure N, are graphed on the coordinate plane below.

Describe a sequence of transformations that will take figure M onto its congruent image, figure N.

Explain your answer.

munotes

EXEMPLARY RESPONSE

42

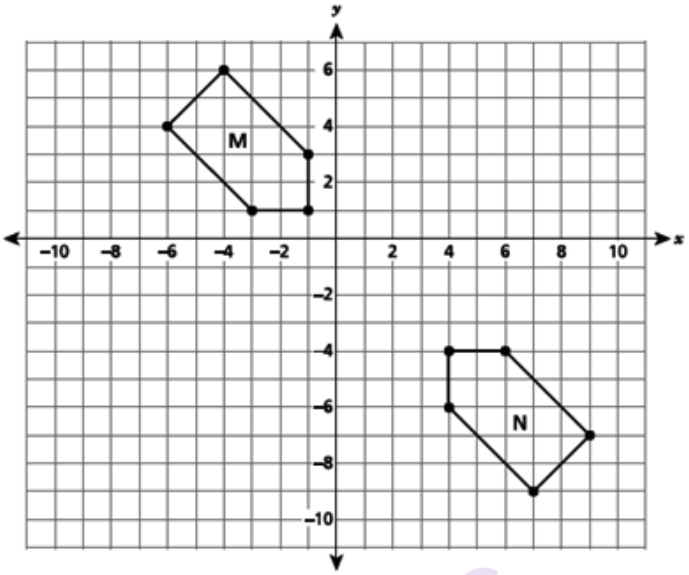

Figure M and its congruent image, figure N, are graphed on the coordinate plane below.

Describe a sequence of transformations that will take figure M onto its congruent image, figure N.

Explain your answer.

Rotate figure M clockwise or counterclockwise 180° about the origin and then translate 3 units to the right and 3 units down

or

Reflect figure M over the x-axis, reflect over the y-axis, and then translate 3 units to the right and 3 units down

or

Reflect figure M over the y-axis, reflect over the x-axis, and then translate 3 units to the right and 3 units down

or

Reflect figure M over the line $y = x$, and then translate 3 units to the right and 3 units down

or

Reflect figure M over the line $y = x - 3$

or other valid process

munotes

42

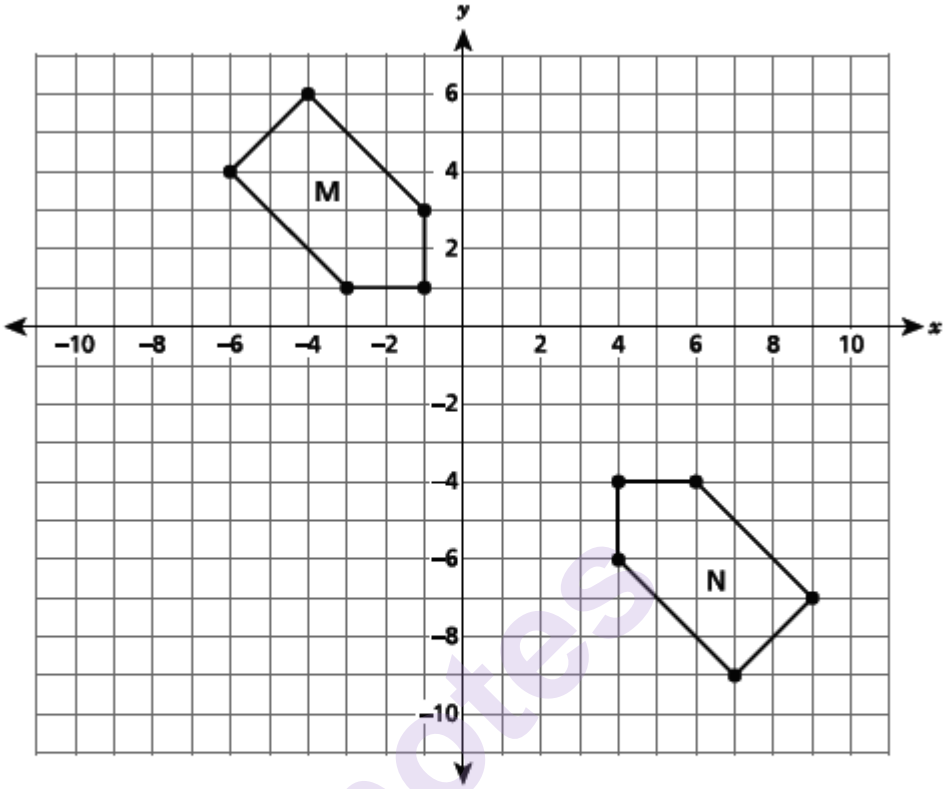

Figure M and its congruent image, figure N, are graphed on the coordinate plane below.

Describe a sequence of transformations that will take figure M onto its congruent image, figure N.

Explain your answer.

First reflect over the x-axis, translate 3 units down, reflect over the y-axis, and then translate 3 units to the right.

munotes

Score Point 2 (out of 2 points)

This response demonstrates a thorough understanding of the mathematical concepts and procedures in the task. A correct sequence of transformations is described to take figure M onto its congruent image, figure N. This response is complete and correct.

GUIDE PAPER 2

42

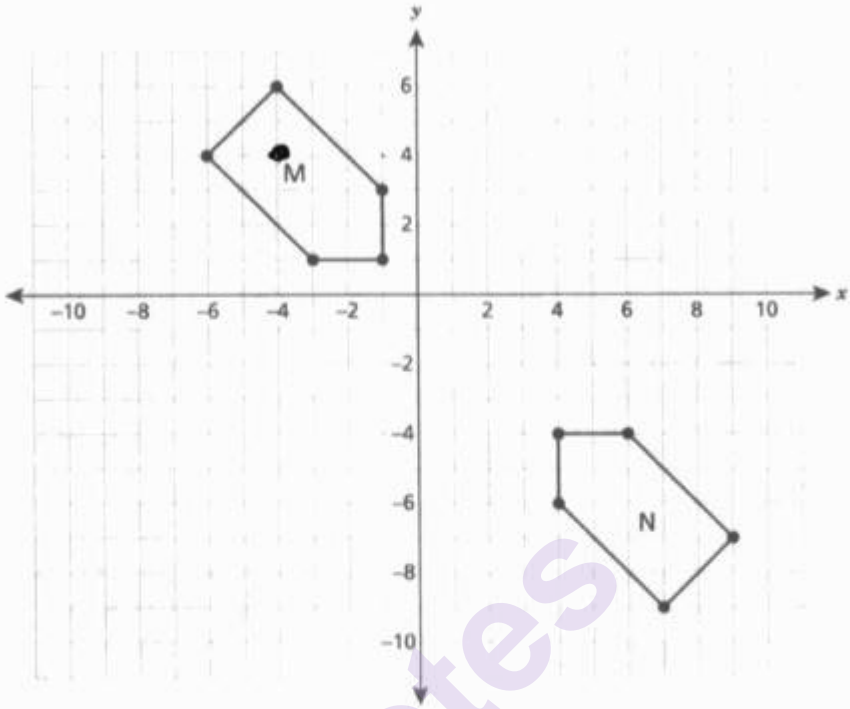

Figure M and its congruent image, figure N, are graphed on the coordinate plane below.

Describe a sequence of transformations that will take figure M onto its congruent image, figure N.

Explain your answer.

A translation of 3 units up then 3 units to the left, and a rotation of 180°

munotes

Score Point 2 (out of 2 points)

This response demonstrates a thorough understanding of the mathematical concepts and procedures in the task. A correct sequence of transformations is described to take figure M onto its congruent image, figure N.

GUIDE PAPER 3

42

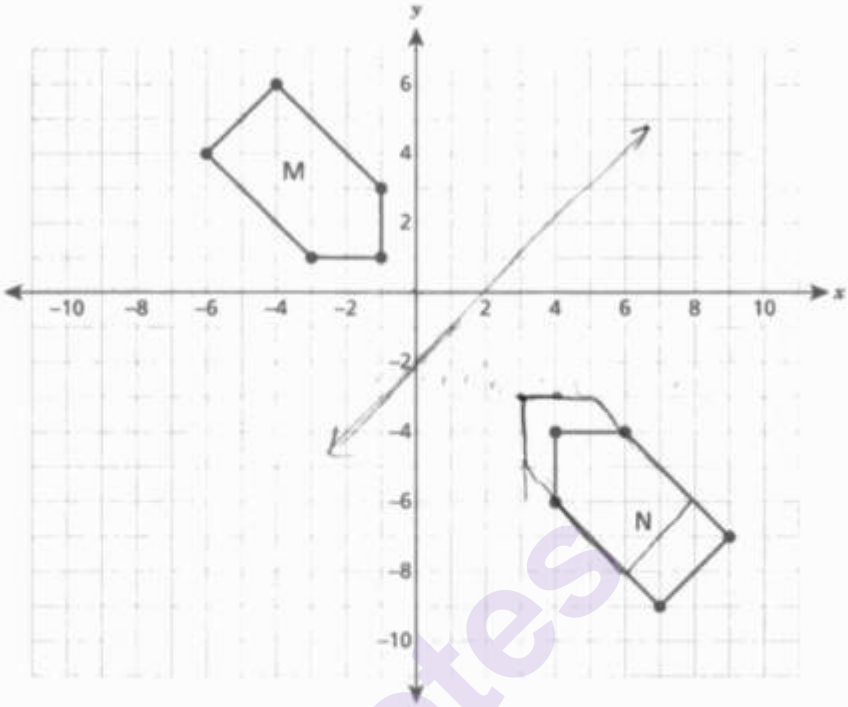

Figure M and its congruent image, figure N, are graphed on the coordinate plane below.

Describe a sequence of transformations that will take figure M onto its congruent image, figure N.

Explain your answer.

~~a trans~~ A reflection of figure M over line y = x-2 followed by ~~and~~ a translation one unit down, one unit right would map figure M on top of figure N.

munotes

Score Point 2 (out of 2 points)

This response demonstrates a thorough understanding of the mathematical concepts and procedures in the task. A correct sequence of transformations is described to take figure M onto its congruent image, figure N.

GUIDE PAPER 4

42

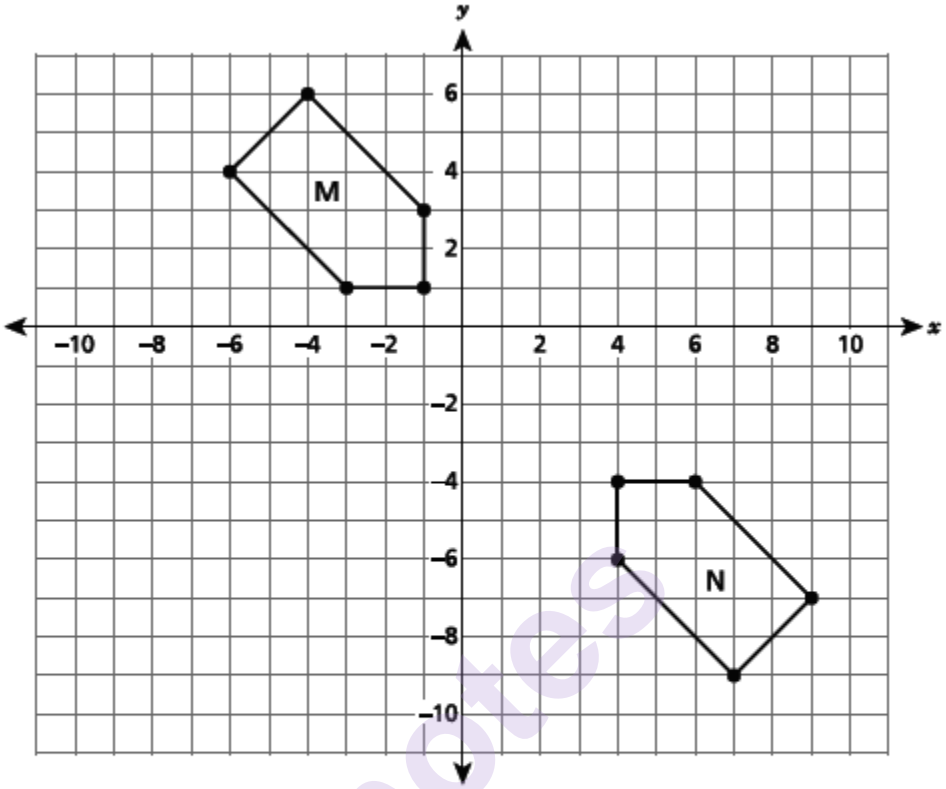

Figure M and its congruent image, figure N, are graphed on the coordinate plane below.

Describe a sequence of transformations that will take figure M onto its congruent image, figure N.

Explain your answer.

M is translated three to the left and two up, then reflected across the x=y line.

munotes

Score Point 1 (out of 2 points)

This response demonstrates only a partial understanding of the mathematical concepts and procedures in the task. The reflection over the line $y = x$ is part of a correct sequence of transformations, but the translation should be three up not "*two up*." This response correctly addresses only some elements of the task.

GUIDE PAPER 5

42

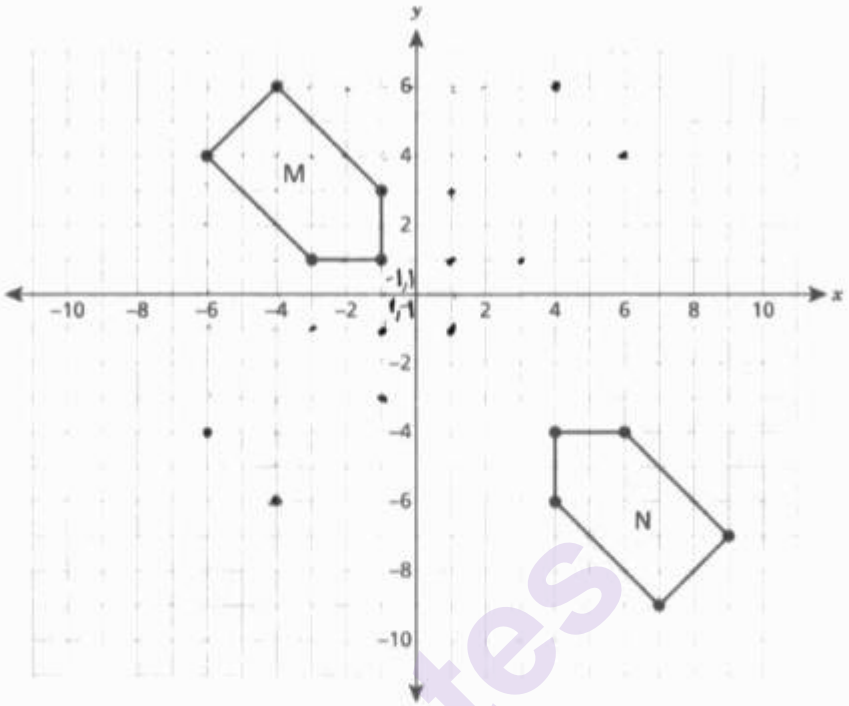

Figure M and its congruent image, figure N, are graphed on the coordinate plane below.

Describe a sequence of transformations that will take figure M onto its congruent image, figure N.

Explain your answer.

Reflection over Y and then a 90° rotation clockwise.

munotes

Score Point 1 (out of 2 points)

This response demonstrates only a partial understanding of the mathematical concepts and procedures in the task. The reflection and rotation correctly transforms figure M into the IV quadrant in the correct orientation; however, the translation is not addressed. This response correctly addresses only some elements of the task.

GUIDE PAPER 6

42

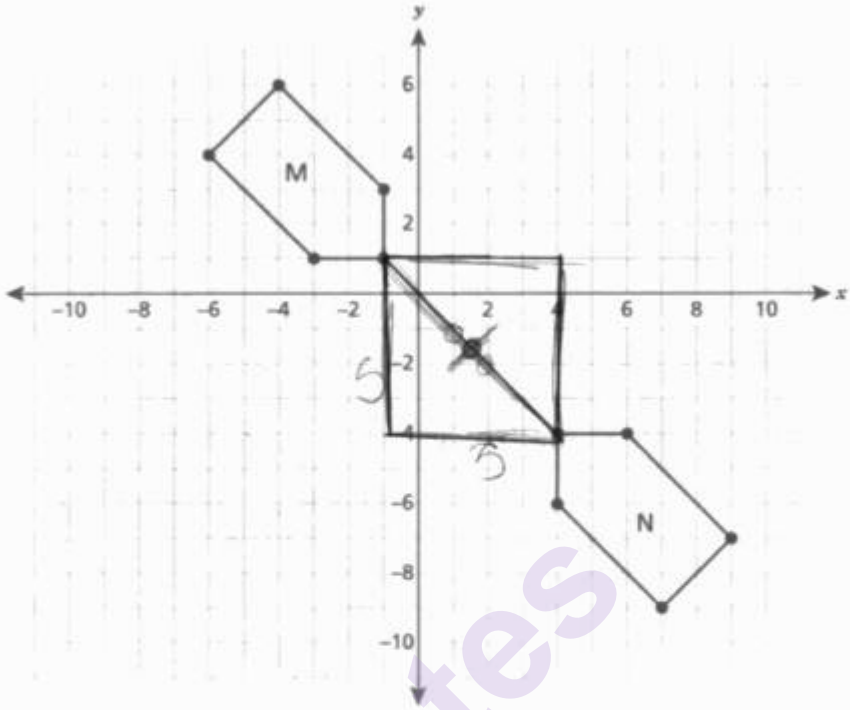

Figure M and its congruent image, figure N, are graphed on the coordinate plane below.

Describe a sequence of transformations that will take figure M onto its congruent image, figure N.

Explain your answer.

They rotated 180° around the point (1.5, 1.5)

mnotes

Score Point 1 (out of 2 points)

This response demonstrates only a partial understanding of the mathematical concepts and procedures in the task. Although the point of rotation is plotted correctly in the figure, an incorrect point is written in the explanation. As plotted in the figure, this transformation would be correct. This response correctly addresses only some elements of the task.

GUIDE PAPER 7

42

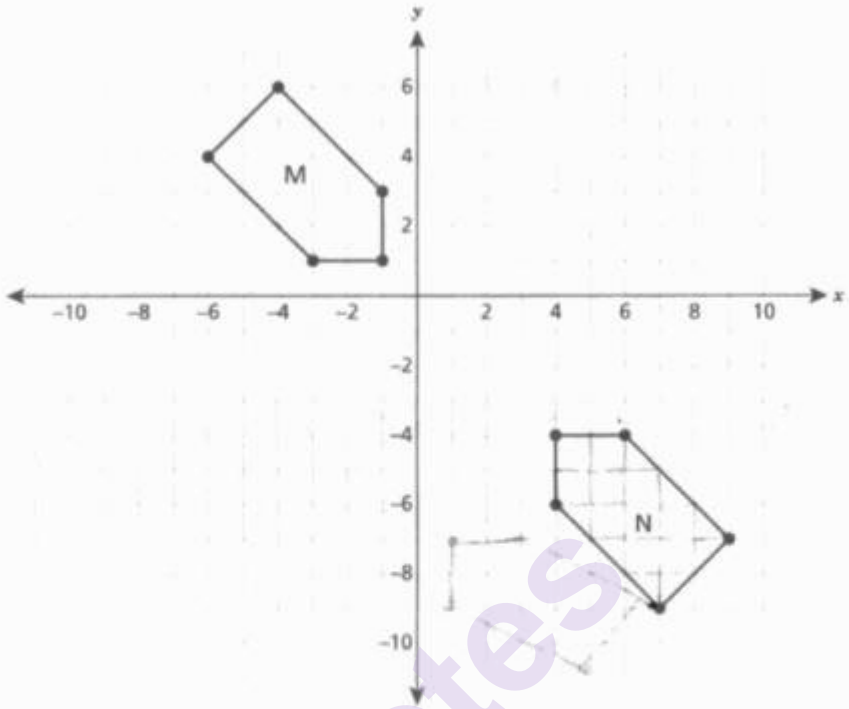

Figure M and its congruent image, figure N, are graphed on the coordinate plane below.

Describe a sequence of transformations that will take figure M onto its congruent image, figure N.

Explain your answer.

The Figure Flipped And rotated Which showed different Point's on the Graph.

Score Point 0 (out of 2 points)

This response is not sufficient to demonstrate even a limited understanding of the mathematical concepts in the task. This response is lacking any detail that could convey any understanding.

42

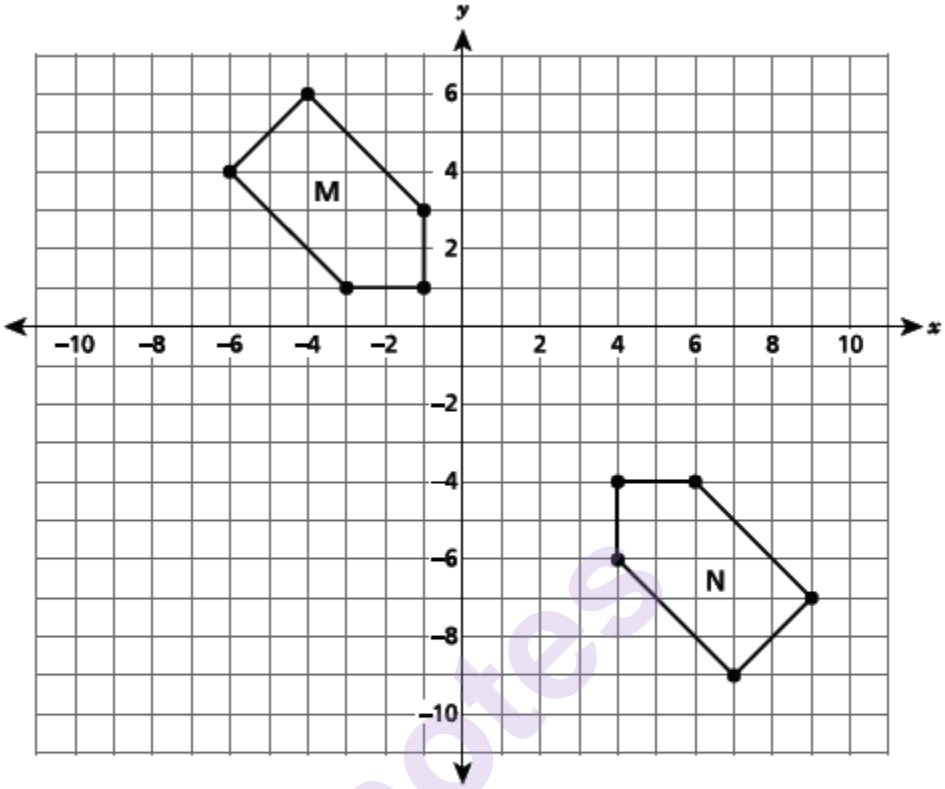

Figure M and its congruent image, figure N, are graphed on the coordinate plane below.

Describe a sequence of transformations that will take figure M onto its congruent image, figure N.

Explain your answer.

You can do a reflection over the x axis and you can move 2 units down.

munotes

Score Point 0 (out of 2 points)

This response is not sufficient to demonstrate even a limited understanding of the mathematical concepts in the task. Although the reflection over the *x*-axis can be part of a correct sequence of transformations, the reflection over the *y*-axis is ignored and an incorrect translation is described.

43

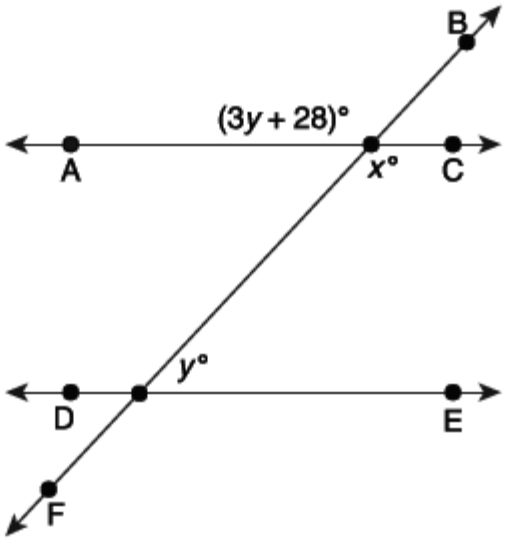

In the figure shown below, $\overleftrightarrow{AC}$ is parallel to $\overleftrightarrow{DE}$ with transversal $\overleftrightarrow{BF}$.

Determine the values of x and y.

Show your work.

munotes

Answer $x =$ _____

$y =$ _____

EXEMPLARY RESPONSE

43

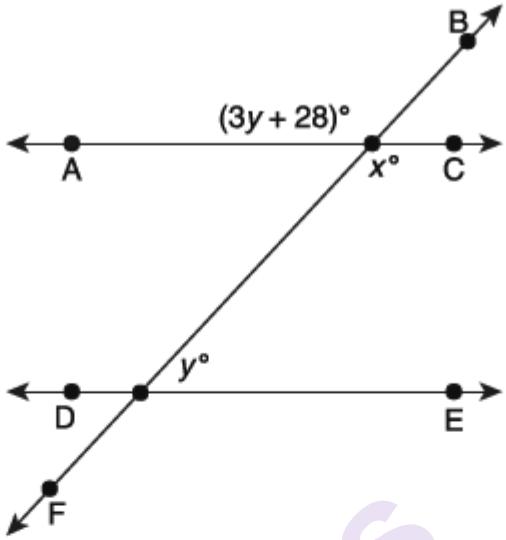

In the figure shown below, $\overleftrightarrow{AC}$ is parallel to $\overleftrightarrow{DE}$ with transversal $\overleftrightarrow{BF}$.

Determine the values of x and y.

Show your work.

Given $\overleftrightarrow{AC}$ is parallel to $\overleftrightarrow{DE}$ with transversal $\overleftrightarrow{BF}$, then

the opposite angles are equivalent, and $3y + 28 = x$,

and the sum of consecutive interior angles is 180°.

$y + (3y + 28) = 180$

$4y + 28 = 180$

$4y = 152$

$y = 38$

Since the sum of supplementary angles is 180°, then

$x + y = 180$

$x + 38 = 180$

$x = 142$

or other valid process

Answer $x =$ 142

$y =$ 38

munotes

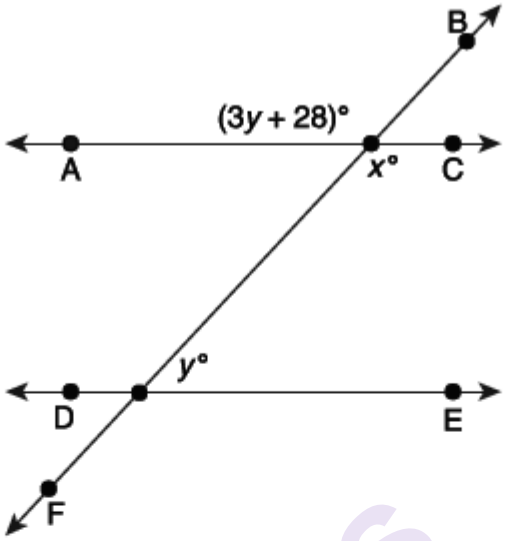

43

In the figure shown below, $\overleftrightarrow{AC}$ is parallel to $\overleftrightarrow{DE}$ with transversal $\overleftrightarrow{BF}$.

Determine the values of x and y.

Show your work.

3y+28+y=180
4y+28=180
4y=152
y=38

38+x=180
x=142

Answer $x =$ 142

$y =$ 38

munotes

Score Point 2 (out of 2 points)

This response demonstrates a thorough understanding of the mathematical concepts and procedures in the task. The solutions are solved using sound algebraic procedures and demonstrating understanding of the supplementary relationship with angles formed by parallel lines cut by a transversal. This response is complete and correct.

GUIDE PAPER 2

43

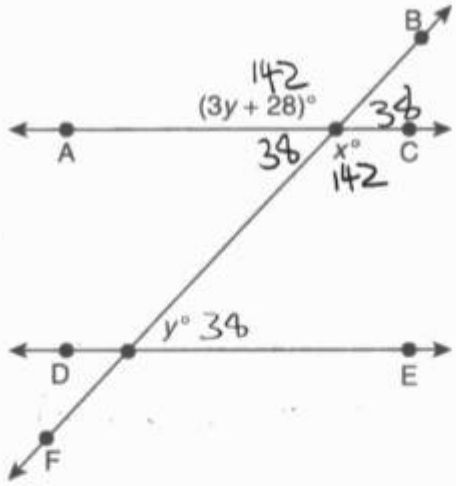

In the figure shown below, $\overleftrightarrow{AC}$ is parallel to $\overleftrightarrow{DE}$ with transversal $\overleftrightarrow{BF}$.

$3(38)+28$

$114+28$

142

Determine the values of x and y.

Show your work.

$3y+28+y=140$

$4y+28=140$

$-28 \quad -28$

$\frac{4y}{4}=\frac{152}{4}$

$y=38$

Answer $x =$ 142

$y =$ 38

munotes

Score Point 2 (out of 2 points)

This response demonstrates a thorough understanding of the mathematical concepts and procedures in the task. The solutions are solved using sound algebraic procedures and demonstrating understanding of the supplementary relationship with angles formed by parallel lines cut by a transversal. This response is complete and correct.

GUIDE PAPER 3

43

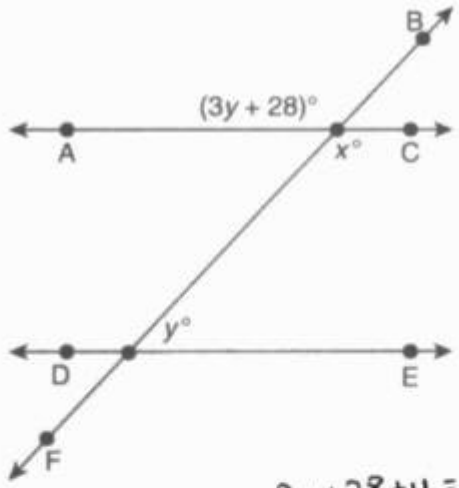

In the figure shown below, $\overleftrightarrow{AC}$ is parallel to $\overleftrightarrow{DE}$ with transversal $\overleftrightarrow{BF}$.

Determine the values of x and y.

Show your work.

$3y+28+y=180$

$4y+\cancel{28}=180$
$-\cancel{28}\ -28$

$\frac{4y}{4}=\frac{152}{4}$

$y=38$

$180-38=142$

$x=142$

Answer $x =$ 142
$y =$ 38

munotes

Score Point 2 (out of 2 points)

This response demonstrates a thorough understanding of the mathematical concepts and procedures in the task. The solutions are solved using sound algebraic procedures and demonstrating understanding of the supplementary relationship with angles formed by parallel lines cut by a transversal. This response is complete and correct.

GUIDE PAPER 4

43

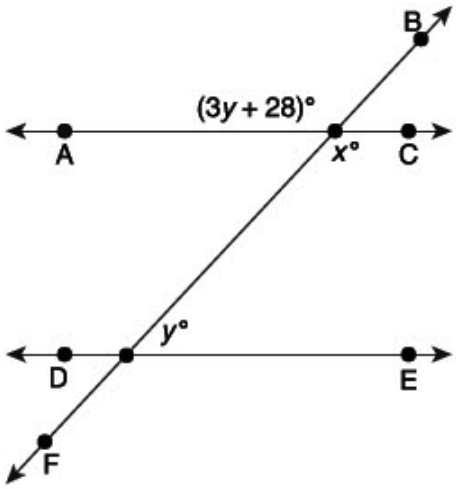

In the figure shown below, $\overleftrightarrow{AC}$ is parallel to $\overleftrightarrow{DE}$ with transversal $\overleftrightarrow{BF}$.

Determine the values of x and y.

Show your work.

$(3y + 28) + y = 180$

$(3y+28)+y=180$

$4y+28=180$

$-28 \quad -28$

$4y=152 \longrightarrow y=38$

$x=152$

Answer $x =$ x=152

$y =$ y=38

munotes

Score Point 1 (out of 2 points)

This response demonstrates only a partial understanding of the mathematical concepts and procedures in the task. The process to solve for y is correct, and the y solution is correct. No work is shown for x, so it is unclear how the incorrect value of x is calculated. This response correctly addresses only some elements of the task.

GUIDE PAPER 5

43

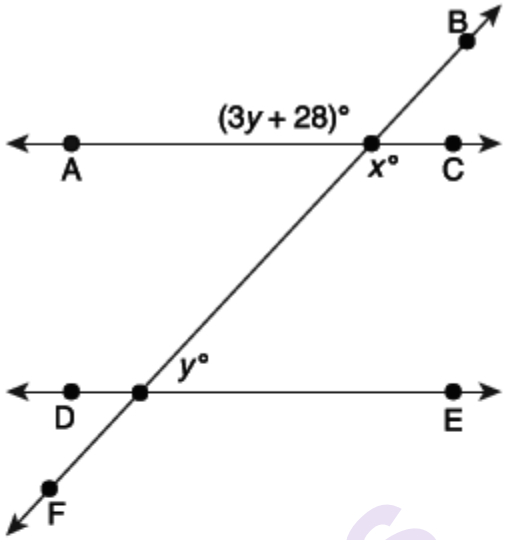

In the figure shown below, $\overleftrightarrow{AC}$ is parallel to $\overleftrightarrow{DE}$ with transversal $\overleftrightarrow{BF}$.

Determine the values of x and y.

Show your work.

X = 3y + 28
D = y
3y + 28 + y = 180
4y + 28 = 180
4y = 152
Y = 38
3(38) + 28 = x
76 + 28=x
X=104

Answer $x =$ 104

$y =$ 38

munotes

Score Point 1 (out of 2 points)

This response demonstrates only a partial understanding of the mathematical concepts and procedures in the task. The value of y is correctly calculated using a sound procedure. A calculation error ($3 \times 38 \neq 76$) results in an incorrect value of x. This response correctly addresses only some elements of the task.

GUIDE PAPER 6

43

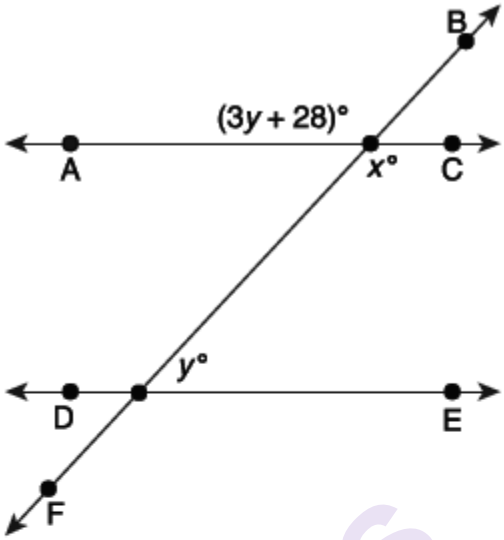

In the figure shown below, $\overleftrightarrow{AC}$ is parallel to $\overleftrightarrow{DE}$ with transversal $\overleftrightarrow{BF}$.

Determine the values of x and y.

Show your work.

3y+28+y=180
4y+28=180
-28 -28
4/4y=152/4
y=38

Answer $x =$

3y+28+x=180
3(38)+28+x=180
114+28+x=180
142+x=180
-142 -142

x=38

$y =$ y=38

munotes

Score Point 1 (out of 2 points)

This response demonstrates only a partial understanding of the mathematical concepts and procedures in the task. The value of y is correctly calculated using a sound procedure. The equation used to solve for x is incorrect. This response correctly addresses only some elements of the task.

43

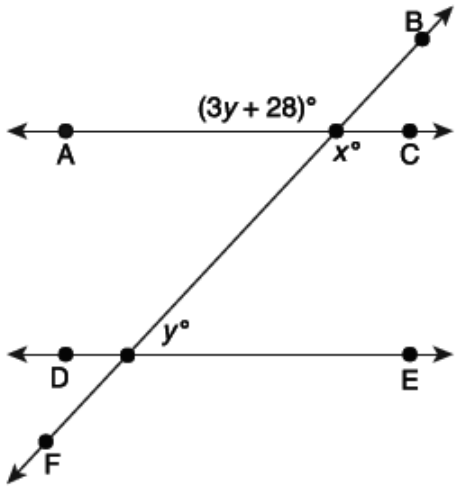

In the figure shown below, $\overleftrightarrow{AC}$ is parallel to $\overleftrightarrow{DE}$ with transversal $\overleftrightarrow{BF}$.

Determine the values of x and y.

Show your work.

$(3y + 28$ degrees$)$
$y = 43$ degrees
$3(43$ degrees$) + 28$ degrees
$= 157$
$x = 136$

Answer $x =$ 43 degrees
I found this by using the protractervthat was given at the beginining of the test.

$y =$ 157 degrees
I found this by using the protracter that was given atthe beginining of the test.

munotes

Score Point 0 (out of 2 points)

This response is not sufficient to demonstrate even a limited understanding of the mathematical concepts in the task. An incorrect procedure is used to determine an incorrect solution.

43

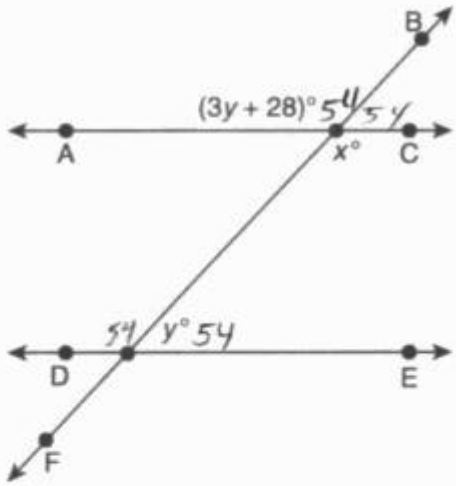

In the figure shown below, $\overleftrightarrow{AC}$ is parallel to $\overleftrightarrow{DE}$ with transversal $\overleftrightarrow{BF}$.

Determine the values of x and y.

Show your work.

$34 + 28 = 180$
$-28 \quad -28$
162

$\frac{34}{3} = \frac{162}{3}$

54
54
108

180
108
72
54

Answer $x =$ 72
$y =$ 54

munotes

Score Point 0 (out of 2 points)

This response is not sufficient to demonstrate even a limited understanding of the mathematical concepts in the task. An incorrect equation is used to solve for the value of y. An error occurs when subtracting 28 ($180 - 28 \neq 162$). The calculated values of x and y do not sum to 180, which shows a lack of understanding of supplementary angles.

44

The steps a student took to solve an equation are shown below.

$$\frac{3}{4}(-8x + 20) = -8(-x - 3)$$

Step 1: $-6x + 15 = 8x + 24$

Step 2: $15 = 2x + 24$

Step 3: $-9 = 2x$

Step 4: $x = -\frac{9}{2}$

What error did the student make and what is the correct value of x?

Explain your answer.

_____

_____

_____

Answer $x =$ _____

munotes

EXEMPLARY RESPONSE

44

The steps a student took to solve an equation are shown below.

$$\frac{3}{4}(-8x + 20) = -8(-x - 3)$$

Step 1: $-6x + 15 = 8x + 24$

Step 2: $15 = 2x + 24$

Step 3: $-9 = 2x$

Step 4: $x = -\frac{9}{2}$

What error did the student make and what is the correct value of x?

Explain your answer.

An error is made in Step 2 when $-6x$ is added to $8x$ to get $2x$, but $6x$ should be added to $8x$ get $14x$. The value of x is $-9/14$.

or other valid explanation

Answer $x =$ $-9/14$

munotes

44

The steps a student took to solve an equation are shown below.

$\frac{3}{4}(-8x + 20) = -8(-x - 3)$

Step 1: $-6x + 15 = 8x + 24$

Step 2: $15 = 2x + 24$

Step 3: $-9 = 2x$

Step 4: $x = -\frac{9}{2}$

$15 = 14x + 24$
$-24 \qquad -24$
$\frac{-9}{14} = \frac{14x}{14}$ $x =$

What error did the student make and what is the correct value of x?

Explain your answer.

The student subtracted 6x from 8x when they wers supposed to add 6x to 8x.

Answer $x = \frac{-9}{14}$

munotes

Score Point 2 (out of 2 points)

This response demonstrates a thorough understanding of the mathematical concepts and procedures in the task. The error is correctly explained. The correct value of x is provided. This response is complete and correct.

44

The steps a student took to solve an equation are shown below.

$$\frac{3}{4}(-8x + 20) = -8(-x - 3)$$

Step 1: $-6x + 15 = 8x + 24$

Step 2: $15 = 2x + 24$

Step 3: $-9 = 2x$

Step 4: $x = -\frac{9}{2}$

What error did the student make and what is the correct value of x?

Explain your answer.

The student made an error in step 1-2. the student did 8x-6x instead of 8x+6x. They end up etting 2x which is wrong.

munotes

Answer $x = \frac{-9}{14}$

Score Point 2 (out of 2 points)

This response demonstrates a thorough understanding of the mathematical concepts and procedures in the task. The error is correctly explained. The correct value of x is provided. This response is complete and correct.

44

The steps a student took to solve an equation are shown below.

$$\frac{3}{4}(-8x + 20) = -8(-x - 3)$$

Step 1: $-6x + 15 = 8x + 24$

Step 2: $15 = 2x + 24$

Step 3: $-9 = 2x$

Step 4: $x = -\frac{9}{2}$

What error did the student make and what is the correct value of x?

Explain your answer.

Step 1 is correct but when he got to step 2 and substracted the 6x to 8x but you are supposed to add it because you have to change the symbol.

munotes

Answer $x =$

-6x + 15 = 8x + 24

15 = 14x + 24
-9 = 14x
$-\frac{9}{14}$

Score Point 2 (out of 2 points)

This response demonstrates a thorough understanding of the mathematical concepts and procedures in the task. The error is correctly explained. The correct value of x is provided. This response is complete and correct.

GUIDE PAPER 4

44

The steps a student took to solve an equation are shown below.

$\frac{3}{4}(-8x + 20) = -8(-x - 3)$

Step 1: $-6x + 15 = 8x + 24$

Step 2: $15 = 2x + 24$

Step 3: $-9 = 2x$

Step 4: $x = -\frac{9}{2}$

What error did the student make and what is the correct value of x?

Explain your answer.

The student didn't do the opposite operation when adding. Instead of doing 6x+8x he didn't change change the negative sign, and he did -6x+8x.

$-6+(-8)$

$15 = 14x + 24$

$-14x = 9$

$-9 = 14x$

Answer $x =$ -0.64

munotes

Score Point 1 (out of 2 points)

This response demonstrates only a partial understanding of the mathematical concepts and procedures in the task. The error is correctly explained; however, the value of x is incorrect as it is rounded or truncated. This response correctly addresses only some elements of the task.

GUIDE PAPER 5

44

The steps a student took to solve an equation are shown below.

$$\frac{3}{4}(-8x + 20) = -8(-x - 3)$$

Step 1: $-6x + 15 = 8x + 24$

Step 2: $15 = 2x + 24$

Step 3: $-9 = 2x$

Step 4: $x = -\frac{9}{2}$

What error did the student make and what is the correct value of x?

Explain your answer.

they subtracted -6x instead of adding it to balance out the equation.

Answer $x =$ -9/14

munotes

Score Point 1 (out of 2 points)

This response demonstrates only a partial understanding of the mathematical concepts and procedures in the task. The value of x is correct. The explanation correctly identifies the location of the mistake; however, an incorrect sign is used: the error should be described as adding $-6x$, or subtracting $6x$. This response correctly addresses only some elements of the task.

GUIDE PAPER 6

44

The steps a student took to solve an equation are shown below.

$$\frac{3}{4}(-8x + 20) = -8(-x - 3)$$

Step 1: $-6x + 15 = 8x + 24$

Step 2: $15 = 2x + 24$

Step 3: $-9 = 2x$

Step 4: $x = -\frac{9}{2}$

What error did the student make and what is the correct value of x?

Explain your answer.

The student didn´t combined like terms correctly.

Answer $x =$ -9/14

munotes

Score Point 1 (out of 2 points)

This response demonstrates only a partial understanding of the mathematical concepts and procedures in the task. The value of x is correct. The explanation is incomplete: it is unclear which terms are being incorrectly combined. This response correctly addresses only some elements of the task.

GUIDE PAPER 7

44

The steps a student took to solve an equation are shown below.

$$\frac{3}{4}(-8x + 20) = -8(-x - 3)$$

Step 1: $-6x + 15 = 8x + 24$ 39

Step 2: $15 = 2x + 24$

Step 3: $-9 = 2x$ $\frac{39}{2} = \frac{2x}{2}$

Step 4: $x = -\frac{9}{2}$ $x = 19.5$

What error did the student make and what is the correct value of x ?

Explain your answer.

The student subtracted 15 - 24 instead of adding it. which gave you 39 then you had to divide it by 2.

Answer $x =$ 19.5

munotes

Score Point 0 (out of 2 points)

This response is not sufficient to demonstrate even a limited understanding of the mathematical concepts in the task. The error is incorrectly identified and explained. The value of x is incorrectly determined. Holistically, no understanding is shown.

44

The steps a student took to solve an equation are shown below.

$$\frac{3}{4}(-8x + 20) = -8(-x - 3)$$

Step 1: $-6x + 15 = 8x + 24$

Step 2: $15 = 2x + 24$

Step 3: $-9 = 2x$

Step 4: $x = -\frac{9}{2}$

What error did the student make and what is the correct value of x?

Explain your answer.

in step 3 the student didnt get rid of the coefficient

Answer $x =$ -4.5

munotes

Score Point 0 (out of 2 points)

This response is not sufficient to demonstrate even a limited understanding of the mathematical concepts in the task. The explanation of the error is incorrect. A decimal equivalent of −9/2 is provided as the solution.

45

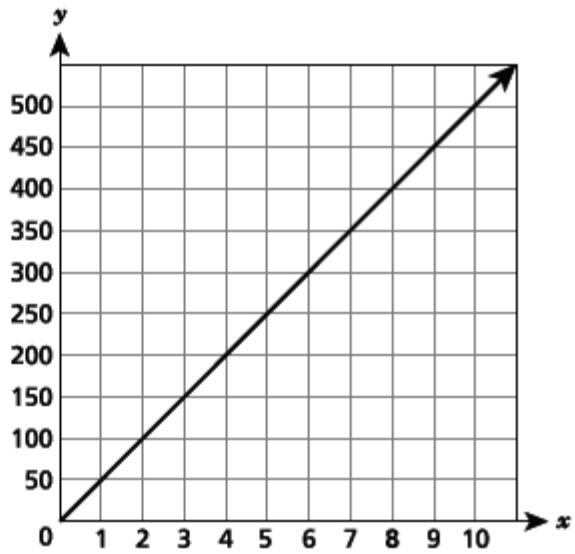

Two functions are represented below.

FUNCTION A

$y = 35x$

FUNCTION B

What is the difference in the rate of change between Function A and Function B ? Be sure to include the rate of change of each function in your answer.

Explain your answer.

munotes

EXEMPLARY RESPONSE

45

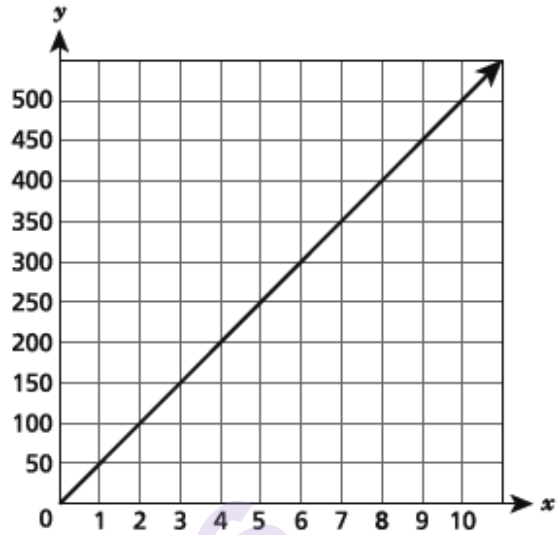

Two functions are represented below.

FUNCTION A

$y = 35x$

FUNCTION B

What is the difference in the rate of change between Function A and Function B ? Be sure to include the rate of change of each function in your answer.

Explain your answer.

Function A has a rate of change of 35, represented by the slope of the given equation.

The line for Function B passes through the points (1, 50), (2, 100), (3, 150), etc. So, the slope is 50 ÷ 1 or a rate of change of 50.

The difference in the rates of change between the two functions is:

50 − 35 = 15 *or* Function B has a rate of change that is 15 units greater than Function A

or

35 − 50 = −15 *or* Function A has a rate of change that is 15 units less than Function B

or other valid explanation

mumotes

45

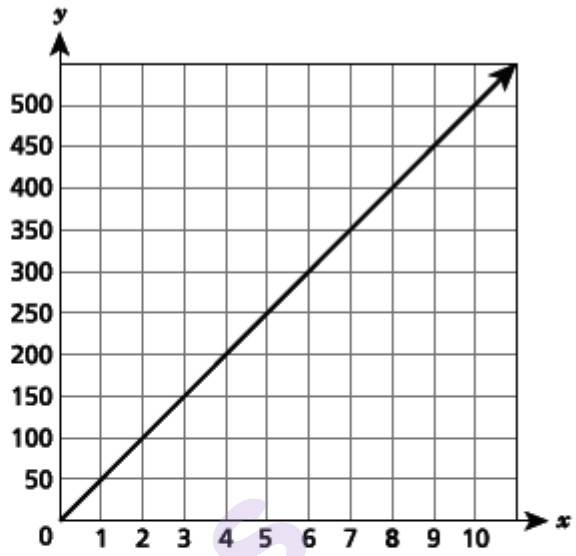

Two functions are represented below.

FUNCTION A

$y = 35x$

FUNCTION B

What is the difference in the rate of change between Function A and Function B ? Be sure to include the rate of change of each function in your answer.

Explain your answer.

function a

$y = 35x$

$m = 35$

function b

$m = \frac{rise}{run} = \frac{50}{1} = 50$

$m = 50$

$50 - 35 = 15$

The difference in rate of change is 15. The rate of change for function b is 50 and the rate of change for function a is 35, and when you subtract 35 from 50, you get a difference of 15.

munotes

Score Point 2 (out of 2 points)

This response demonstrates a thorough understanding of the mathematical concepts and procedures in the task. The rates of change are correctly determined for both functions. The difference in the rates of change between the functions is correctly explained. This response is complete and correct.

GUIDE PAPER 2

45

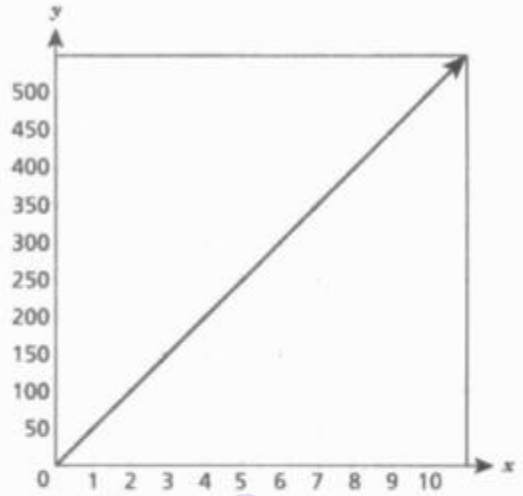

Two functions are represented below.

FUNCTION A

$y = 35x$

FUNCTION B

What is the difference in the rate of change between Function A and Function B ? Be sure to include the rate of change of each function in your answer.

Explain your answer.

The difference in the rate of change between Function A and Function B is -15. This is because the rate of change in Function A is 35 and the rate of change in Function B is 50. 35 - 50 = -15

mumotes

Score Point 2 (out of 2 points)

This response demonstrates a thorough understanding of the mathematical concepts and procedures in the task. The rates of change are correctly determined for both functions. The difference in the rates of change between the functions is correctly explained. This response is complete and correct.

GUIDE PAPER 3

45

Two functions are represented below.

FUNCTION A

$y = 35x$

FUNCTION B

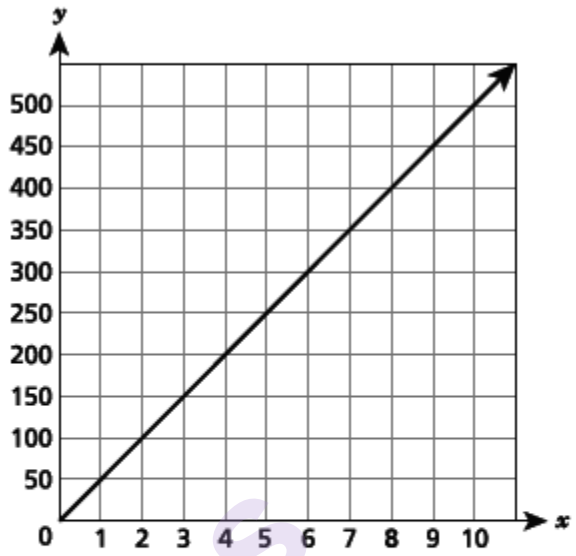

What is the difference in the rate of change between Function A and Function B ? Be sure to include the rate of change of each function in your answer.

Explain your answer.

The difference is 15 because the rate of change for funcion A is 35 and function B is 50, and 50-35=15.

munotes

Score Point 2 (out of 2 points)

This response demonstrates a thorough understanding of the mathematical concepts and procedures in the task. The rates of change are correctly determined for both functions. The difference in the rates of change between the functions is correctly explained. This response is complete and correct.

GUIDE PAPER 4

45

Two functions are represented below.

FUNCTION A

$y = 35x$

FUNCTION B

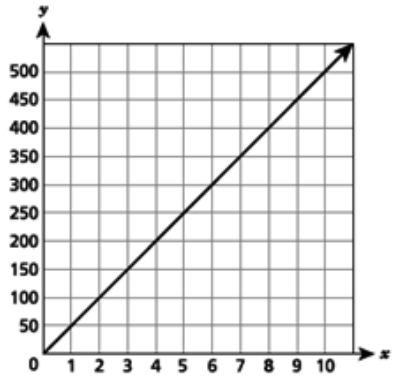

What is the difference in the rate of change between Function A and Function B ? Be sure to include the rate of change of each function in your answer.

Explain your answer.

$m = \frac{\Delta y}{\Delta x}$

$m = \frac{150-100}{3-2}$

$m = \frac{50}{1}$

$m = 50$

$y = mx + b$

$100 = 50(2) + b$

$100 = 100 + b$

$-100 \quad -100$

$0 = b$

$y = 50x$

munotes

Score Point 1 (out of 2 points)

This response demonstrates only a partial understanding of the mathematical concepts and procedures in the task. A correct equation is written for Function B, and the rate of change is correctly identified and defined for this function; however, the rate of change for Function A and the difference in the rates of change between the functions are not addressed. This response correctly addresses only some elements of the task.

GUIDE PAPER 5

45

Two functions are represented below.

FUNCTION A

$y = 35x$

FUNCTION B

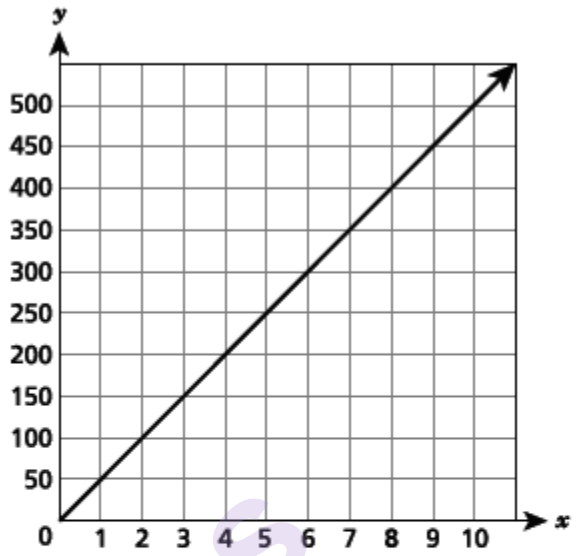

What is the difference in the rate of change between Function A and Function B ? Be sure to include the rate of change of each function in your answer.

Explain your answer.

function b goes $y = \frac{50}{1}x$

function a goes $y = \frac{35}{1}x$

meaning function B is a faster rate of change

munotes

Score Point 1 (out of 2 points)

This response demonstrates only a partial understanding of the mathematical concepts and procedures in the task. The rates of change of both functions are correctly identified, but the difference in the rates of change between the functions is not calculated. This response correctly identifies only some elements of the task.

GUIDE PAPER 6

45

Two functions are represented below.

FUNCTION A

$y = 35x$

FUNCTION B

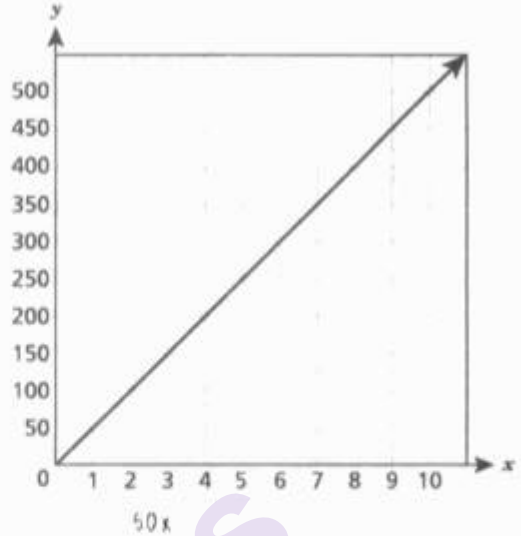

What is the difference in the rate of change between Function A and Function B ? Be sure to include the rate of change of each function in your answer.

Explain your answer.

The difference in rates of change in Function A and B is 15x. Since Fuction A has a rate of change of 35x, and Function B has a rate of change of 50x; subtracting the two constant rates gives a difference of 15x.

munotes

Score Point 1 (out of 2 points)

This response demonstrates only a partial understanding of the mathematical concepts and procedures in the task. The value of the coefficients represents correct rates of change; however, attaching the variable x is not correct. Again, the value of the coefficient represents the difference in the rates of change between the functions; however, attaching the variable x is not correct. This response correctly addresses only some elements of the task.

GUIDE PAPER 7

45

Two functions are represented below.

FUNCTION A

$y = 35x$

FUNCTION B

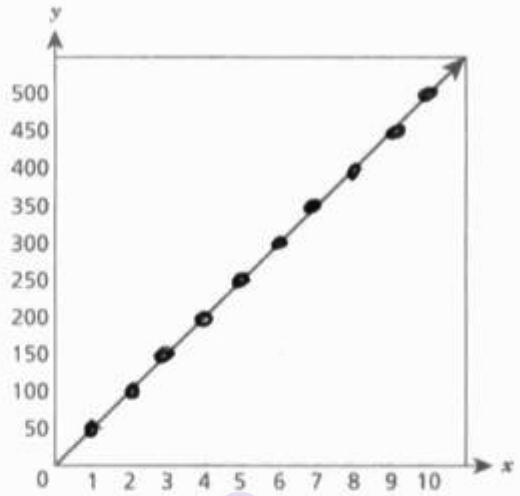

What is the difference in the rate of change between Function A and Function B ? Be sure to include the rate of change of each function in your answer.

Explain your answer.

Function b will stay constant because it keep increasing by 50. function A doesn't stay constant

munotes

Score Point 0 (out of 2 points)

This response is not sufficient to demonstrate even a limited understanding of the mathematical concepts in the task. Although the response contains the correct rate of 50 for Function B, the explanation is contradictory. The difference in the rates of change between the functions is not calculated.

45

Two functions are represented below.

FUNCTION A

$y = 35x$

FUNCTION B

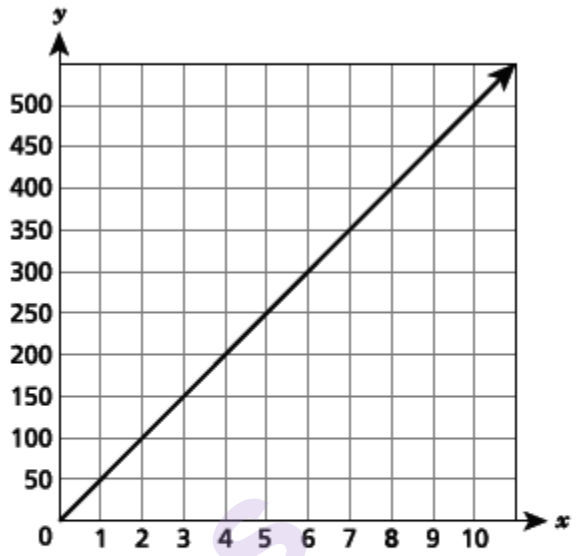

What is the difference in the rate of change between Function A and Function B ? Be sure to include the rate of change of each function in your answer.

Explain your answer.

the rate of change for a is 35 while b is 2 so the difference is 32.

munotes

Score Point 0 (out of 2 points)

This response is not sufficient to demonstrate even a limited understanding of the mathematical concepts in the task. The rate of change for B is incorrect, and the difference between the provided rate of change of Function A and that of Function B is incorrectly calculated.

46

At the beach, a child uses a container in the shape of a cylinder to build a sand castle. The child completely fills the container with sand.

- The container has a height of 10 inches and a diameter of 12 inches.
- There are 231 cubic inches in one gallon of sand.

What is the approximate volume of sand, in gallons, in the container? Round your answer to the nearest gallon.

Show your work.

munotes

Answer _____ gallons

EXEMPLARY RESPONSE

46

At the beach, a child uses a container in the shape of a cylinder to build a sand castle. The child completely fills the container with sand.

- The container has a height of 10 inches and a diameter of 12 inches.
- There are 231 cubic inches in one gallon of sand.

What is the approximate volume of sand, in gallons, in the container? Round your answer to the nearest gallon.

Show your work.

$V = \pi r^2 h$

$r = \frac{1}{2}d$, so $r = \frac{1}{2}(12) = 6$ inches

$V = \pi 6^2(10) = 360\pi$ cubic inches *or* 1131 cubic inches

(While using a value such as 1131 in place of 360π is the result of early rounding, in that the full value displayed on the calculator is very cumbersome and unwieldy, it is acceptable in this instance to use the rounded value because this does not detract from demonstrating a full understanding.)

To convert to gallons, divide by 231, so

$V = 360\pi \div 231 \approx 4.8959$ gallons

Then round to the nearest gallon, which is 5.

or other valid process

Answer 5 gallons

munotes

46

At the beach, a child uses a container in the shape of a cylinder to build a sand castle. The child completely fills the container with sand.

- The container has a height of 10 inches and a diameter of 12 inches.
- There are 231 cubic inches in one gallon of sand.

$\frac{}{2} = 6$

What is the approximate volume of sand, in gallons, in the container? Round your answer to the nearest gallon.

Show your work.

$V = \pi r^2 \cdot h$

$\pi (6)^2 \cdot 10$

$\pi\, 36 \cdot 10$

360π

1130.97

$\cancel{xxx}\ 4.89597$

$231 \overline{)1130.97}$

924

206.97

about

Answer 5 gallons

munotes

Score Point 2 (out of 2 points)

This response demonstrates a thorough understanding of the mathematical concepts and procedures in the task. The volume of the sand is correctly calculated and rounded to the nearest gallon to determine the correct solution. This response is complete and correct.

GUIDE PAPER 2

46

At the beach, a child uses a container in the shape of a cylinder to build a sand castle. The child completely fills the container with sand.

- The container has a height of 10 inches and a diameter of 12 inches.
- There are 231 cubic inches in one gallon of sand.

What is the approximate volume of sand, in gallons, in the container? Round your answer to the nearest gallon.

Show your work.

$V = \pi r^2 h$

$V = \pi \cdot 6^2 \cdot 10$

$V = 1130.97$

$$\begin{array}{r} 4.89 \\ 231\overline{)1130.97} \end{array}$$

Answer 5 gallons

munotes

Score Point 2 (out of 2 points)

This response demonstrates a thorough understanding of the mathematical concepts and procedures in the task. The volume of the sand is correctly calculated and rounded to the nearest gallon to determine the correct solution. This response is complete and correct.

GUIDE PAPER 3

46

At the beach, a child uses a container in the shape of a cylinder to build a sand castle. The child completely fills the container with sand.

- The container has a height of 10 inches and a diameter of 12 inches.
- There are 231 cubic inches in one gallon of sand.

What is the approximate volume of sand, in gallons, in the container? Round your answer to the nearest gallon.

Show your work.

$V = \pi \times r^2 \times h$

$V = \pi \times 6^2 \times 10$

$V = 360\pi \text{ inches}^3$

$360\pi \text{inches}^3 \div 231\text{inches}^3$ /gallon

=_approximately_5_gallons

Answer 5 gallons

munotes

Score Point 2 (out of 2 points)

This response demonstrates a thorough understanding of the mathematical concepts and procedures in the task. The volume of the sand is correctly calculated and rounded to the nearest gallon to determine the correct solution. This response is complete and correct.

GUIDE PAPER 4

46

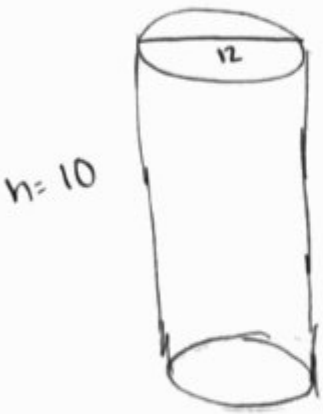

At the beach, a child uses a container in the shape of a cylinder to build a sand castle. The child completely fills the container with sand.

- The container has a height of 10 inches and a diameter of 12 inches.
- There are 231 cubic inches in one gallon of sand.

What is the approximate volume of sand, in gallons, in the container? Round your answer to the nearest gallon.

Show your work.

$V = \pi r^2 h$

$V = \pi 6^2 10$

$\pi 36 \cdot 10$

$\pi \cdot 360$

$\frac{1130.97}{231} = 4.89$

Answer 4 gallons

munotes

Score Point 1 (out of 2 points)

This response demonstrates only a partial understanding of the mathematical concepts and procedures in the task. The volume of the sand is correctly calculated. The conversion to gallons uses the correct process, but the solution is not rounded to the nearest gallon. This response correctly addresses only some elements of the task.

GUIDE PAPER 5

46

At the beach, a child uses a container in the shape of a cylinder to build a sand castle. The child completely fills the container with sand.

- The container has a height of 10 inches and a diameter of 12 inches.
- There are 231 cubic inches in one gallon of sand.

What is the approximate volume of sand, in gallons, in the container? Round your answer to the nearest gallon.

Show your work.

12/2=6^2=36*10=360/231 1.558... about 2

Answer About 2 gallons

munotes

Score Point 1 (out of 2 points)

This response demonstrates only a partial understanding of the mathematical concepts and procedures in the task. The value of π is omitted while computing the volume of the sand. A correct process is used to convert to gallons, and the provided solution is rounded to the nearest gallon. This response correctly addresses only some elements of the task.

GUIDE PAPER 6

46

At the beach, a child uses a container in the shape of a cylinder to build a sand castle. The child completely fills the container with sand.

- The container has a height of 10 inches and a diameter of 12 inches.
- There are 231 cubic inches in one gallon of sand.

What is the approximate volume of sand, in gallons, in the container? Round your answer to the nearest gallon.

Show your work.

$v = \pi r \times r \times h$
$v = \pi \times 6 \times 6 \times 10$
$v = \pi \times 360$
$v = 1131$

munotes

Answer v=1131 gallons

Score Point 1 (out of 2 points)

This response demonstrates only a partial understanding of the mathematical concepts and procedures in the task. The volume of the sand is correctly calculated, but the conversion to gallons is not addressed. This response correctly addresses only some elements of the task.

GUIDE PAPER 7

46

At the beach, a child uses a container in the shape of a cylinder to build a sand castle. The child completely fills the container with sand.

- The container has a height of 10 inches and a diameter of 12 inches.
- There are 231 cubic inches in one gallon of sand.

What is the approximate volume of sand, in gallons, in the container? Round your answer to the nearest gallon.

Show your work.

$V = \pi r^2 h$

$V = \pi 12^2 10 = 1440$

$1440 \div 231 = 6.23 =$

6

Answer 6 gallons

munotes

Score Point 0 (out of 2 points)

Although the provided solution is correctly converted to the nearest gallon, holistically, this response is not sufficient to demonstrate even a limited understanding of the mathematical concepts embodied in the task. The diameter is used for the radius in the equation. While calculating the volume, π is written in the equation, but ignored in the work.

46

At the beach, a child uses a container in the shape of a cylinder to build a sand castle. The child completely fills the container with sand.

- The container has a height of 10 inches and a diameter of 12 inches.
- There are 231 cubic inches in one gallon of sand.

What is the approximate volume of sand, in gallons, in the container? Round your answer to the nearest gallon.

Show your work.

$V = \pi r^2 h$
$V = \pi\ 24^2\ 10$
$V = 5760\pi$

munotes

Answer $V = 5760\pi$ gallons

Score Point 0 (out of 2 points)

This response is not sufficient to demonstrate even a limited understanding of the mathematical concepts in the task. Double the value of the diameter is used for the radius in the volume equation, which is a conceptual error. The volume of the sand is not converted to gallons.

47

Determine the solution to the equation shown below.

$$3.2 - \frac{1}{2}(x + 4) = 4.8x + 2 - 5.2x$$

Show your work.

Answer $x =$ _____

munotes

EXEMPLARY RESPONSE

47

Determine the solution to the equation shown below.

$$3.2 - \frac{1}{2}(x + 4) = 4.8x + 2 - 5.2x$$

Show your work.

$3.2 - \frac{1}{2}(x + 4) = 4.8x + 2 - 5.2x$

$3.2 - \frac{1}{2}x - 2 = 4.8x + 2 - 5.2x$

$1.2 - \frac{1}{2}x = 2 - 0.4x$

$-0.8 - \frac{1}{2}x = -0.4x$

$-0.8 = 0.1x$

$x = -8$

or other valid process

munotes

Answer $x =$ -8

47

Determine the solution to the equation shown below.

$$3.2 - \frac{1}{2}(x + 4) = 4.8x + 2 - 5.2x$$

Show your work.

$3.2 - \frac{1}{2}x(-2) = \boxed{4.8x} + 2 \boxed{5.2x}$

$1.2 - .5x = -.4x + 2$

$-2.00 + .5x \quad +.5x \quad -2$

$\frac{-.8}{.1} = \frac{.1x}{.1}$

$\boxed{x = -8}$

CK

$3.2 - \frac{1}{2}(-8+4) = 4.8(-8) + 2 - 5.2(-8)$

$3.2 - \frac{1}{2}(-4) = -38.4 + 2 + 41.6$

$3.2 + 2 = 5.2$

$5.2 = 5.2$ ✓

Answer $x =$ -8

munotes

Score Point 2 (out of 2 points)

This response demonstrates a thorough understanding of the mathematical concepts and procedures in the task. The equation is solved correctly using mathematically sound procedures. Although not required, the solution is checked. This response is complete and correct.

GUIDE PAPER 2

47

Determine the solution to the equation shown below.

$$3.2 - \frac{1}{2}(x + 4) = 4.8x + 2 - 5.2x$$

Show your work.

$3.2 - \frac{1}{2}(x+4) = 4.8x + 2 - 5.2x$

$3.2 - \frac{1}{2}x - 2 = 4.8x + 2 - 5.2x$

$3.2-2=5.3x+2-5.2x$

$1.2=0.1x+2$

$-0.8=0.1x$

$x=-8$

Answer $x =$ x=-8

munotes

Score Point 2 (out of 2 points)

This response demonstrates a thorough understanding of the mathematical concepts and procedures in the task. The equation is solved correctly using mathematically sound procedures. This response is complete and correct.

GUIDE PAPER 3

47

Determine the solution to the equation shown below.

$$3.2 - \frac{1}{2}(x + 4) = 4.8x + 2 - 5.2x$$

Show your work.

3.2 - 1/2x -2 - 2 = -0.4x
-0.8=0.1x
.1x=-0.8
x = -8

Answer $x =$ -8

munotes

Score Point 2 (out of 2 points)

This response demonstrates a thorough understanding of the mathematical concepts and procedures in the task. The equation is solved correctly using mathematically sound procedures. The amount of work shown is sufficient for full credit. This response is complete and correct.

GUIDE PAPER 4

47

Determine the solution to the equation shown below.

$$3.2 - \frac{1}{2}(x + 4) = 4.8x + 2 - 5.2x$$

Show your work.

1.2 - 1/2 x = -0.4 x +2

-8

Answer $x =$ -8

munotes

Score Point 1 (out of 2 points)

This response demonstrates only a partial understanding of the mathematical concepts and procedures in the task. Although the equation is solved correctly, the work to show how the solution is obtained is limited.

GUIDE PAPER 5

47

Determine the solution to the equation shown below.

$$3.2 - \frac{1}{2}(x + 4) = 4.8x + 2 - 5.2x$$

Show your work.

$3.2 - \frac{1}{2}(x+4) = 4.8x + 2 - 5.2x$

$3.2 - 0.5x - 2 = -0.4x + 2$

$1.2 - 0.5x = -0.4x + 2$

$+0.4x \quad +0.4x$

$1.2 - 0.1x = 2$

$-1.2 \quad -1.2$

$\frac{0.1x}{-1} = \frac{0.8}{-0.1}$

$x = 8$

Answer $x =$ 8

munotes

Score Point 1 (out of 2 points)

This response demonstrates only a partial understanding of the mathematical concepts and procedures in the task. The distribution property is used correctly, and the like terms are combined correctly, but a sign error occurs in the final step. This response contains an incorrect solution but applies a mathematically appropriate process.

GUIDE PAPER 6

47

Determine the solution to the equation shown below.

$$3.2 - \frac{1}{2}(x + 4) = 4.8x + 2 - 5.2x$$

Show your work.

$3.2 - \frac{1}{2}x + 2 = -0.4x + 2$

$5.2 - \frac{1}{2}x = -0.4x + 2$

$5.2 = 0.1x + 2$

$3.2 = 0.1x$

$x = 32$

Answer $x =$ $x=32$

munotes

Score Point 1 (out of 2 points)

This response demonstrates only a partial understanding of the mathematical concepts and procedures in the task. An error is made when distributing ($-\frac{1}{2} \times 4 \neq 2$). The rest of the work is correct. This response correctly addresses only some elements of the task.

47

Determine the solution to the equation shown below.

$$3.2 - \frac{1}{2}(x + 4) = 4.8x + 2 - 5.2x$$

Show your work.

3.2-1/2(x+4)=4.8x+2-5.2x
3.2-1/2+4x= 4.8x+2-5.2x
3.2-1/2+4x= -0.4x+2
3.2-1/2= -4.4x+2
1.2-1/2=-4.4x
0.7=-4.4x
x=-6.285714286...

Answer $x =$ -6.285714286...

munotes

Score Point 0 (out of 2 points)

This response is not sufficient to demonstrate even a limited understanding of the mathematical concepts in the task. A distribution error occurs ($-\frac{1}{2}(x + 4) \neq -\frac{1}{2} + 4x$). The final solution is incorrectly obtained with an inverted division ($x = -\frac{0.7}{4.4}$, not $x = -\frac{4.4}{0.7}$). Holistically, this response shows no overall understanding of how to solve this equation.

47

Determine the solution to the equation shown below.

$$3.2 - \frac{1}{2}(x + 4) = 4.8x + 2 - 5.2x$$

Show your work.

$3.2 - 0.5(x+4) = 4.8x + 2 - 5.2x$

$3.2 - 0.5x - 2x = 4.8x + 2 - 5.2x$

$3.2 - 2.5x = -0.4x + 2$

$-3.2 + 0.4x \quad +0.4x - 3.2$

$\frac{-2.1x}{2.1} = \frac{-1.2}{2.1}$

$x = -0.57$

Answer $x =$ -0.57

munotes

Score Point 0 (out of 2 points)

This response is not sufficient to demonstrate even a limited understanding of the mathematical concepts in the task. An error is made when distributing ($-0.5(x + 4) \neq -0.5x - 2x$). The final division should be a division by −2.1 on both sides, which would make the solution positive. The solution is inappropriately rounded.

48

Three equations are listed below.

- $y = x(3x + 2)$
- $y = \frac{x}{3} + 2$
- $y = 2 - 3x$

Identify one linear equation and one nonlinear equation from the list. State a reason why each equation you identified is linear or nonlinear.

Linear equation _____

State your reason.

_____

_____

_____

Nonlinear equation _____

State your reason.

_____

_____

_____

munotes

EXEMPLARY RESPONSE

48

Three equations are listed below.

- $y = x(3x + 2)$
- $y = \frac{x}{3} + 2$
- $y = 2 - 3x$

Identify one linear equation and one nonlinear equation from the list. State a reason why each equation you identified is linear or nonlinear.

Linear equation $y = x/3 + 2$ *or* $y = 2 - 3x$

State your reason.

The equation is linear if x has an exponent of 0 or 1. In either equation x has an exponent of 1.

or

The equation is in the $y = mx + b$ format, which is a standard linear form.

or

When graphed, a straight line is drawn.

or other valid reason

Nonlinear equation $y = x(3x + 2)$

State your reason.

The equation $y = x(3x + 2)$ is a quadratic equation, which is nonlinear, and its graph is a parabola (curve). When substituting values into this equation for x, the function does not increase at a constant rate.

x	y
0	0
1	5
2	16

or other valid reason

munotes

48

Three equations are listed below.

- $y = x(3x + 2)$
- $y = \frac{x}{3} + 2$
- $y = 2 - 3x$

Identify one linear equation and one nonlinear equation from the list. State a reason why each equation you identified is linear or nonlinear.

Linear equation $y = \frac{x}{3} + 2$

State your reason.

x is to the first power, If it is to the first power it is a linear equation, the highest degree of x is 1

Nonlinear equation $y = x(3x+2)$

State your reason.

$y = x(3x+2) = y = 3x^2 + 2x$, this is a nonlinear equation because x is to the second power (the highest degree of

munotes

Score Point 3 (out of 3 points)

This response demonstrates a thorough understanding of the mathematical concepts and procedures in the task. A correct linear equation is chosen, and a correct explanation is provided. A correct nonlinear equation is chosen, and a correct explanation is provided. This response is complete and correct.

48

Three equations are listed below.

- $y = x(3x + 2)$
- $y = \frac{x}{3} + 2$
- $y = 2 - 3x$

Identify one linear equation and one nonlinear equation from the list. State a reason why each equation you identified is linear or nonlinear.

Linear equation $y = \frac{x}{3} + 2$

State your reason.

The x's power goes to 1 which makes it linear.

Nonlinear equation $y=x(3x+2)$

State your reason.

When you distribute the x it will be x^2 and for the equation to be linear the x has to be to the power of 0 or 1.

munotes

Score Point 3 (out of 3 points)

This response demonstrates a thorough understanding of the mathematical concepts and procedures in the task. A correct linear equation is chosen, and a correct explanation is provided. A correct nonlinear equation is chosen, and a correct explanation is provided. This response is complete and correct.

GUIDE PAPER 3

48

Three equations are listed below.

- $y = x(3x + 2)$ $3x^2 + 2x$
- $y = \frac{x}{3} + 2$
- $y = 2 - 3x$

Identify one linear equation and one nonlinear equation from the list. State a reason why each equation you identified is linear or nonlinear.

Linear equation 2-3x

State your reason.

The equation fits into y=mx+b format, and has a negative line/slope

Nonlinear equation x(3x+2)

State your reason.

It's a quadratic equation, due to the x being squared; the equation doesn't have a straight line.

mynotes

Score Point 3 (out of 3 points)

This response demonstrates a thorough understanding of the mathematical concepts and procedures in the task. Correct equations are identified as linear and nonlinear, and the explanations are sufficient to show a thorough understanding. Writing expressions instead of equations is considered inconsequential.

GUIDE PAPER 4

48

Three equations are listed below.

- $y = x(3x + 2)$
- $y = \frac{x}{3} + 2$
- $y = 2 - 3x$

Identify one linear equation and one nonlinear equation from the list. State a reason why each equation you identified is linear or nonlinear.

Linear equation $y=2-3x$

State your reason.

It is in y=mx+b form, so it is linear.

Nonlinear equation $y=x(3x+2)$

State your reason.

The x will not be to the first power because $1x+3x=3x^2$. so it is not linear

munoes

Score Point 2 (out of 3 points)

This response demonstrates a partial understanding of the mathematical concepts and procedures in the task. Correct linear and nonlinear equations are identified. The explanation of the linear equation is correct, but the explanation of the nonlinear equation contains an incorrect statement. The variable x to the power of 0 is not addressed and will make an equation linear. This response appropriately addresses most but not all aspects of the task.

48

Three equations are listed below.

- $y = x(3x + 2)$
- $y = \frac{x}{3} + 2$
- $y = 2 - 3x$

Identify one linear equation and one nonlinear equation from the list. State a reason why each equation you identified is linear or nonlinear.

Linear equation $y = 2 - 3x$

State your reason.

The exponent on the x isn't a number other than 1 or 0.

Nonlinear equation $y = x(3x+2)$

State your reason.

The x is being distributed.

munotes

Score Point 2 (out of 3 points)

This response demonstrates a partial understanding of the mathematical concepts and procedures in the task. Correct linear and nonlinear equations are chosen. The explanation of the linear equation is correct and is understood to mean that the exponent on the *x* must be 1 or 0. The nonlinear equation is insufficiently explained. This response appropriately addresses most but not all aspects of the task.

GUIDE PAPER 6

48

Three equations are listed below.

- $y = x(3x + 2)$
- $y = \frac{x}{3} + 2$
- $y = 2 - 3x$

Identify one linear equation and one nonlinear equation from the list. State a reason why each equation you identified is linear or nonlinear.

Linear equation $\frac{x}{3} + 2$

State your reason.

This equation has a constant rate of change.

Nonlinear equation $x(3x+2)$

State your reason.

This equation does not have a constant rate of change.

munotes

Score Point 2 (out of 3 points)

This response demonstrates a partial understanding of the mathematical concepts and procedures in the task. Correct linear and nonlinear equations are chosen. The explanations are not specific enough as they do not show how the rates of change are related to the algebraic forms of the equations. This response appropriately addresses most but not all aspects of the task.

GUIDE PAPER 7

48

Three equations are listed below.

- $y = x(3x + 2)$
- $y = \frac{x}{3} + 2$
- $y = 2 - 3x$

Identify one linear equation and one nonlinear equation from the list. State a reason why each equation you identified is linear or nonlinear.

Linear equation $y = \frac{x}{3} + 2$

State your reason.

Because it's written like a linear equation is written ($y = mx + b$)

Nonlinear equation $y = 2 - 3x$

State your reason.

the x is on the end and it shouldn't be.

munotes

Score Point 1 (out of 3 points)

This response demonstrates only a limited understanding of the mathematical concepts and procedures in the task. A correct linear equation is chosen with a valid explanation. An incorrect nonlinear equation is chosen, and an incorrect explanation is provided. This response reflects a lack of essential understanding.

48

Three equations are listed below.

- $y = x(3x + 2)$
- $y = \frac{x}{3} + 2$
- $y = 2 - 3x$

$y = 3x^2 + 7$

Identify one linear equation and one nonlinear equation from the list. State a reason why each equation you identified is linear or nonlinear.

Linear equation $y = 2-3x$

State your reason.

The equation is linear because it is not exponential

Nonlinear equation $y = x(3x+2)$

State your reason.

The equation is exponential

munotes

Score Point 1 (out of 3 points)

This response demonstrates only a limited understanding of the mathematical concepts and procedures in the task. Correct linear and nonlinear equations are chosen. The explanations are not completely accurate, but holistically, there is some understanding that an exponential equation is nonlinear. This response reflects a lack of essential understanding.

48

Three equations are listed below.

- $y = x(3x + 2)$
- $y = \frac{x}{3} + 2$
- $y = 2 - 3x$

Identify one linear equation and one nonlinear equation from the list. State a reason why each equation you identified is linear or nonlinear.

Linear equation y= 2-3x is linear.

State your reason.

because it has an exponent of 1 or zero.

Nonlinear equation y=x/3+2

State your reason.

because the x is a fraction.

munotes

Score Point 1 (out of 3 points)

This response demonstrates only a limited understanding of the mathematical concepts and procedures in the task. A correct linear equation is chosen. The explanation of the linear equation does not make it clear that the exponent is attached to a variable, but correctly identifies the exponent as being only 1 or 0. An incorrect nonlinear equation is chosen, and an incorrect explanation is provided. This response reflects a lack of essential understanding.

48

Three equations are listed below.

- $y = x(3x + 2)$
- $y = \frac{x}{3} + 2$
- $y = 2 - 3x$

Identify one linear equation and one nonlinear equation from the list. State a reason why each equation you identified is linear or nonlinear.

Linear equation y=2-3x

State your reason.

because it fits in to the equation format, y=mx+b
y=2-3x and there is a soloution

Nonlinear equation y=x/3+2

State your reason.

it has a fraction and has to be divided and cannot be pluged in to fit a graph.

munotes

Score Point 0 (out of 3 points)

This response is not sufficient to demonstrate even a limited understanding of the mathematical concepts in the task. Although a correct linear equation is chosen, the explanation does not clearly identify $y = mx + b$ as linear, and inappropriately suggests that having a solution is important for determining linearity. An incorrect nonlinear equation is chosen, and an incorrect explanation is provided.

48

Three equations are listed below.

- $y = x(3x + 2)$
- $y = \frac{x}{3} + 2$
- $y = 2 - 3x$

Identify one linear equation and one nonlinear equation from the list. State a reason why each equation you identified is linear or nonlinear.

Linear equation $y=x(3x+2)$

State your reason.

Because it goes in a stright line I think.

Nonlinear equation $y=\frac{x}{3}+2$

State your reason.

Because it does not go stright.

munotes

Score Point 0 (out of 3 points)

This response is not sufficient to demonstrate even a limited understanding of the mathematical concepts in the task. Incorrect linear and nonlinear equations are chosen, so even though the reasons convey the concept of linearity, holistically, this response shows no overall understanding.

munotes

munotes

munotes